Practical Plant Anatomy exam
13/4/2022

Q1

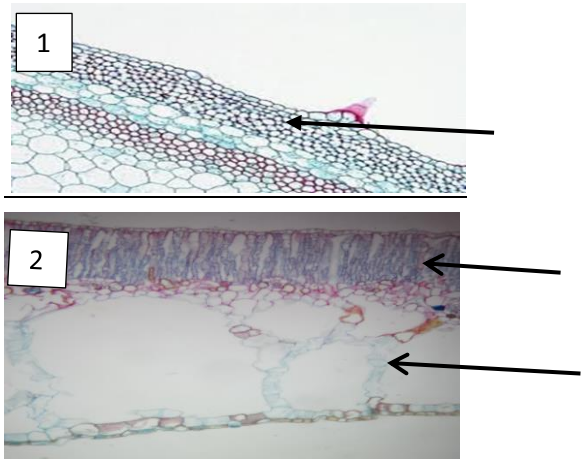

/ Identify the pointed parts and write its scientific name.

Q2

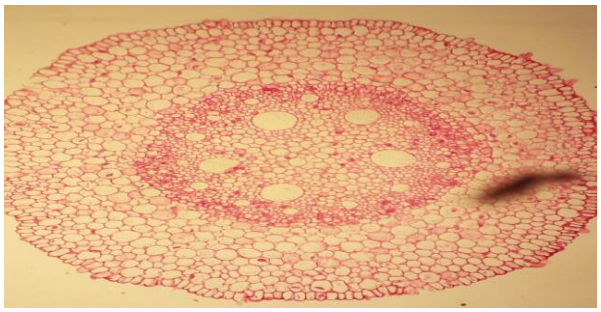

/ Identify the slide and write its scientific name.

Q3

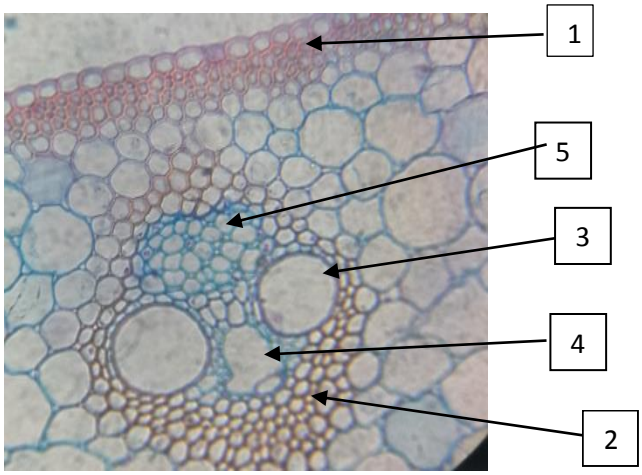

/ Identify the pointed parts and write its scientific name + TYPE OF THE VASCULAR BUNDLE.

Q4

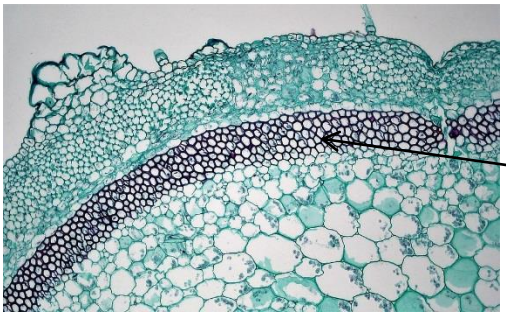

/A- Identify the pointed part and write its scientific name.

Q5

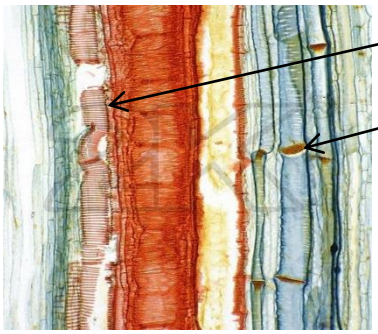

/ Identify the pointed part and write its scientific name.

Q6

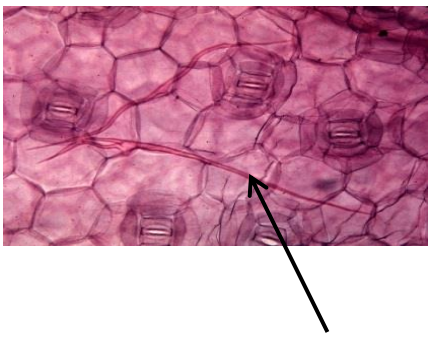

// Identify the pointed part and write its scientific name.

Q7

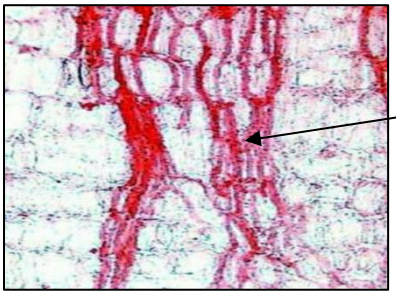

/ Identify the slide and write its scientific name.

Q8

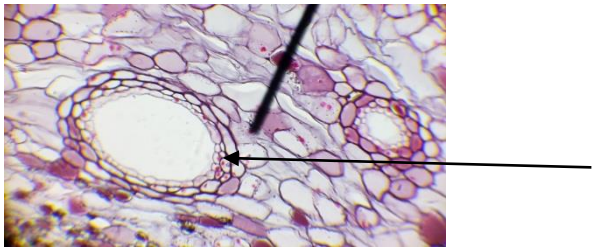

/ Identify the pointed part and write its scientific name.

Q9

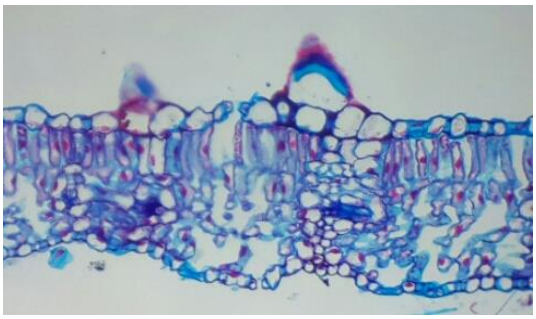

/A- Identify the slide and write its scientific name

Q10

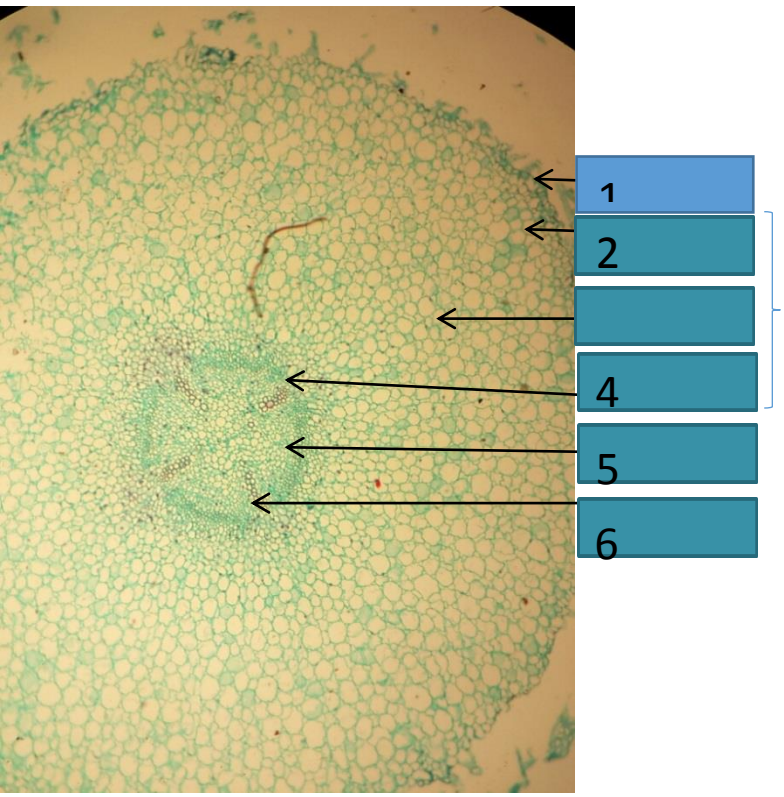

/A- Identify the slide and write the pointed part with the plant scientific name.