Practical Plant Taxonomy Examination

Name: **Date: 17/11/2022**

Group: **Time: 1hr.**

Q1/ Identify these slides with scientific name:

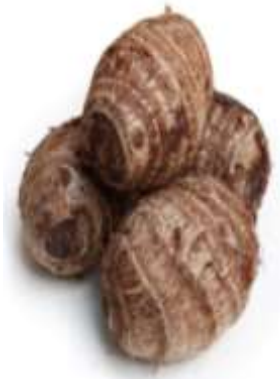	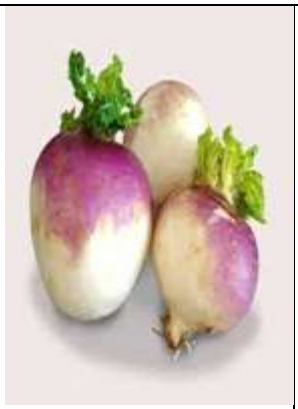	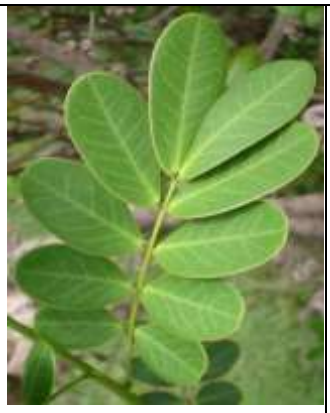	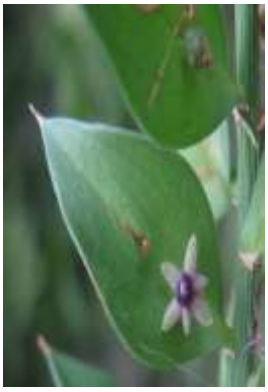	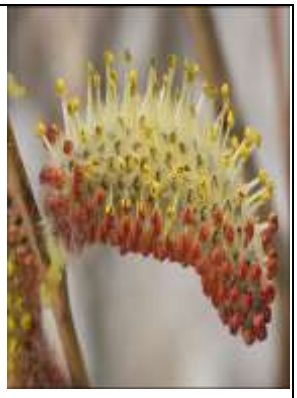

Q2/ In these slides write the:

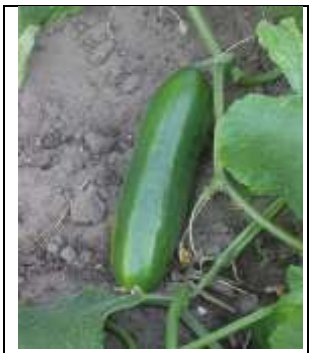	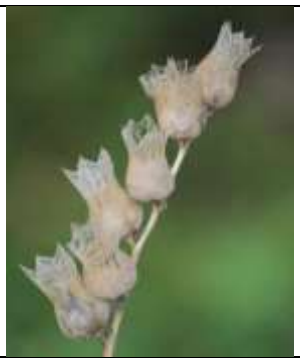	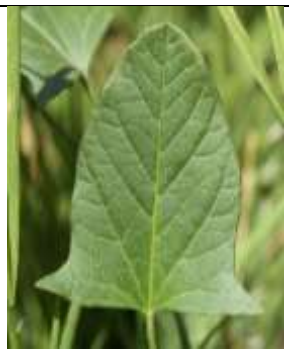	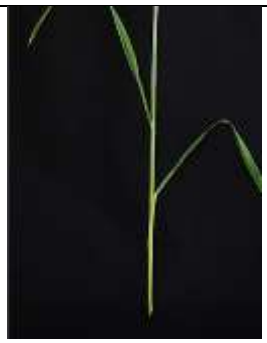	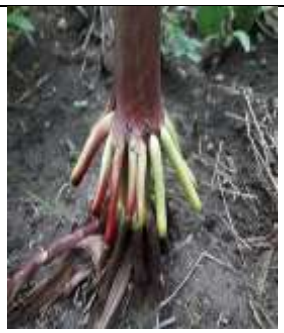
S.N:	**S.N:**	**S.N:**	**S.N:**	**S.N:**
Type of stem:	**Type of calyx:**	**Shape of blade:**	**Type of phyllotaxy**	**Type of root:**

Q3/ Answer the following question for these plants:

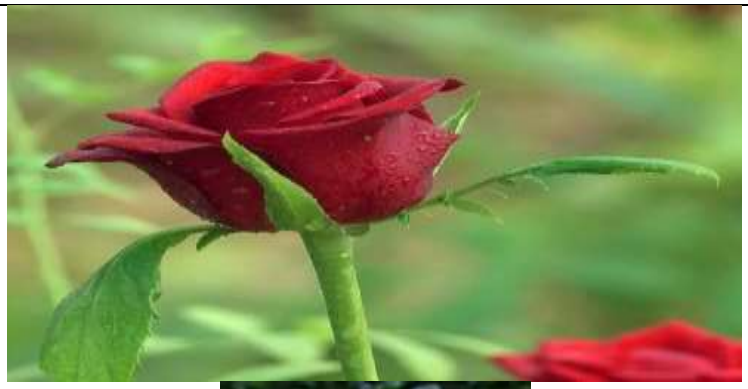 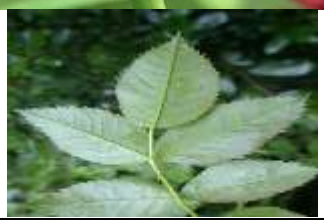	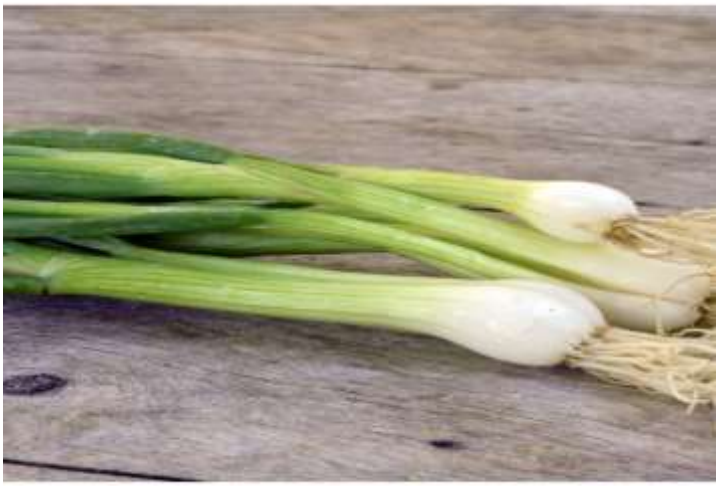
S.N. **Perianth state** **Stem types** **Blade margin**	**S.N.** **Types of root** **Types of stem** **Blade shape**

Q4/ In these slides write the:

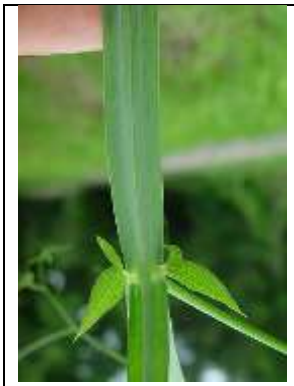	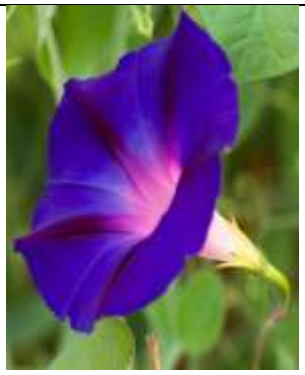	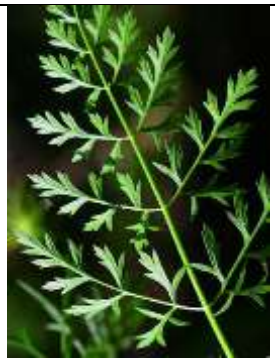	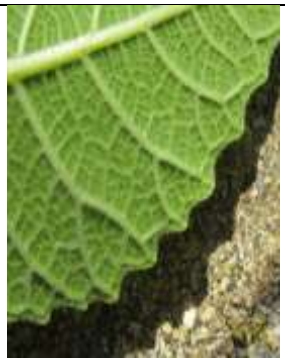	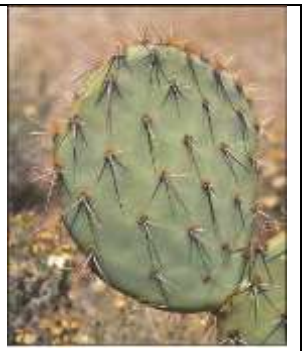
S.N.:	**S.N.:**	**S.N.:**	**S.N.:**	**S.N.:**
Stem shape:	**Flower symmetry:**	**Type of compound leaf:**	**Type of leaf margin:**	**Type of stem:**

Q5/ Write the types of flower according to the reproductive system:

Q6/ Answer the following question:

1. Stem function

2. 1-Root is green, cylindrical descending axis of the plant that usually grows into the soil. (TRUE or FALSE)
3. Androecium is the …….. parts of a flower.
4. Define Monecious plant

Q7: Answer the following question:

S.N:	**S.N:**	**S.N:**	**S.N:**	**S.N:**
Type of root:	**Type of stem:**	**Shape of compound leaf:**	**Type of venation**	**Type of stipule:**

Q8/ **In these slides write the:**

S.N:	**S.N:**	**S.N:**	**S.N:**	**S.N:**
Type of leaf:	**Calyx united:**	**Flower type according to the reproductive system:**	**Type of venation**	**Type of stipule:**

Good Luck

Dr. Shilan Abdulaziz Husain ***Dr. Trifa Dhahir Saber***